Name Date

¼

QUARTER OF SHAPES 1

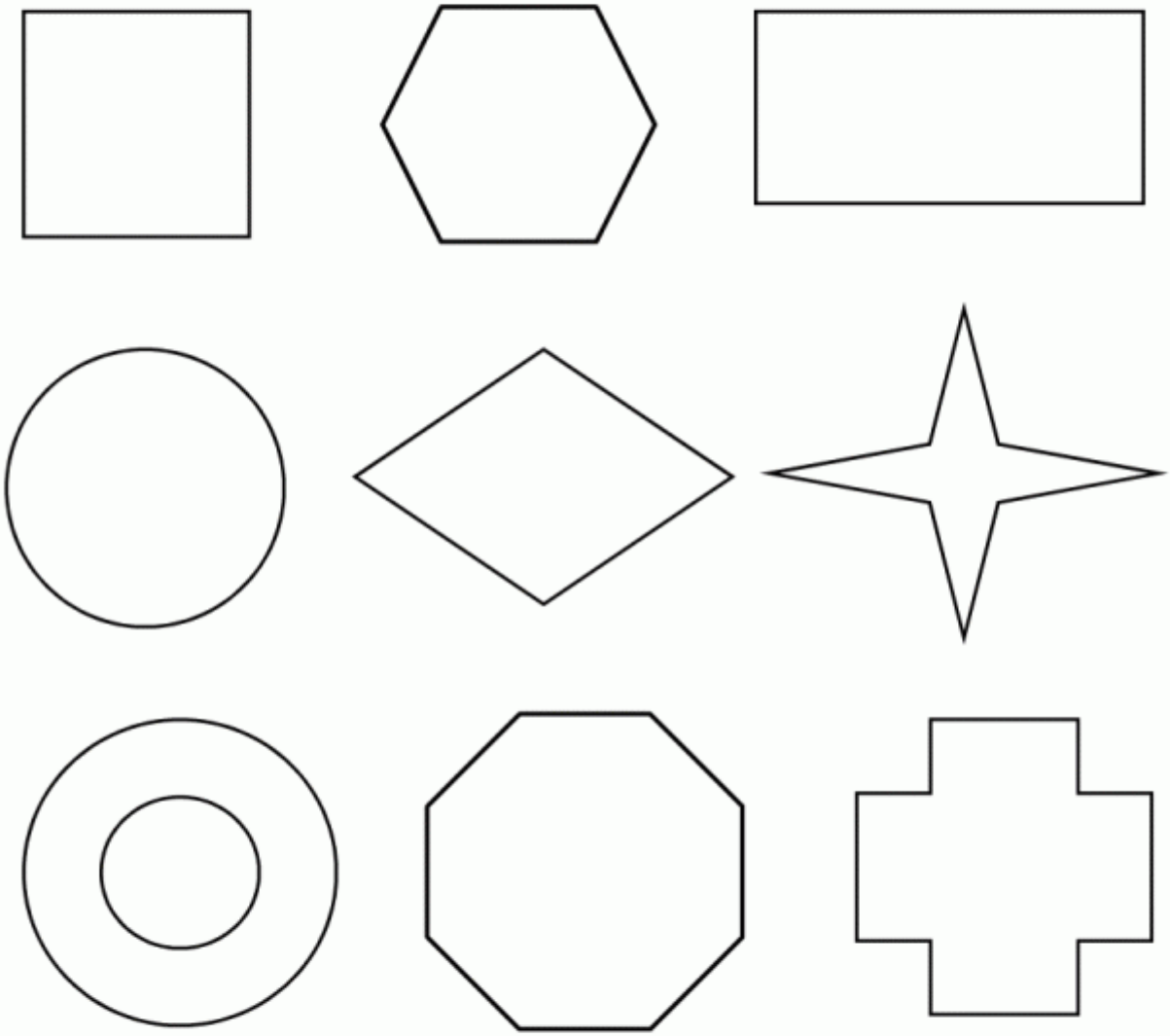

Shade in a quarter (or a fourth) of each of the shapes below.

Remember – when you quarter a shape, you split it into **four equal** parts, and shade one of them.

Free Math Sheets, Math Games and Math Help
MATH-SALAMANDERS.COM