Name _____

Horizontal Addition

Read the problem. Write the answer on the line.

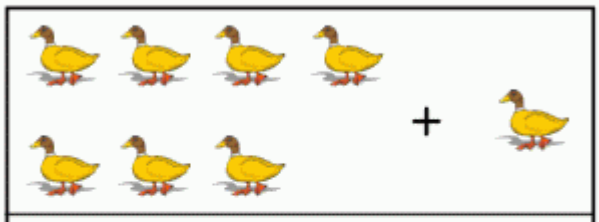

7 + 1 = ____

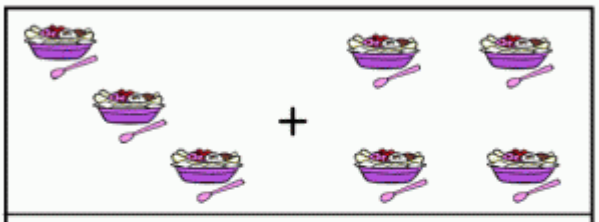

3 + 4 = ____

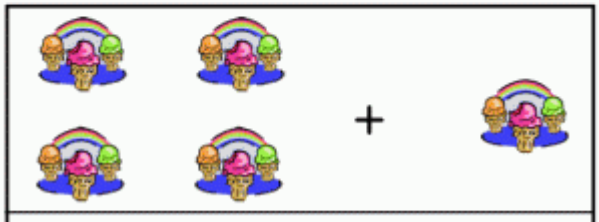

4 + 1 = ____

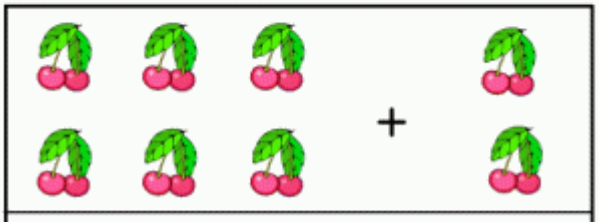

6 + 3 = ____

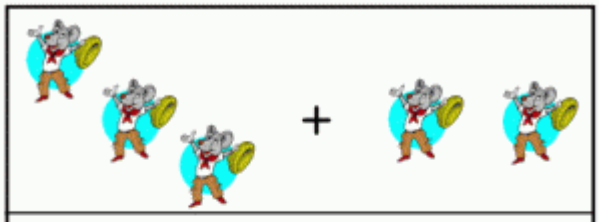

3 + 2 = ____

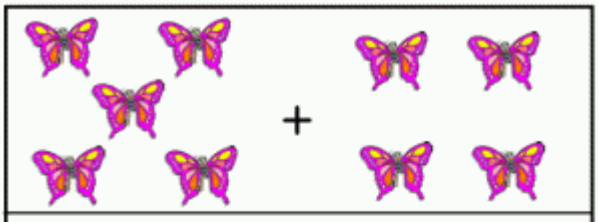

5 + 4 = ____

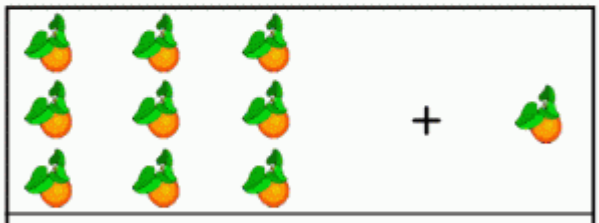

9 + 1 = ____

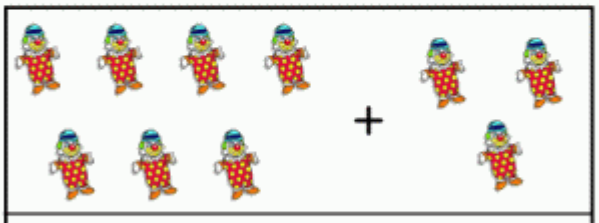

7 + 3 = ____

Copyright@ 2009 Comp Ed, Inc.