Name: _____

Comparing Measurements

Directions: Compare two objects and describe the difference between the two using words like **bigger, smaller, taller, shorter, thicker, thinner, heavier,** and **lighter.**

1.

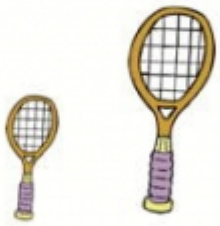

2.

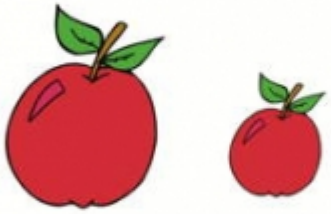

3.

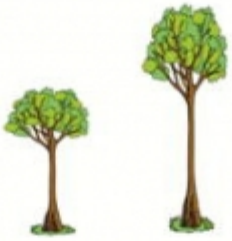

4.

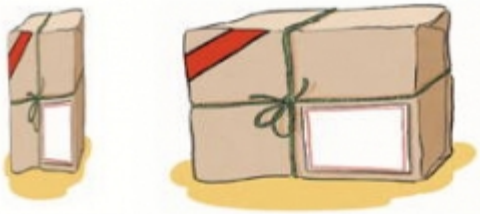

5.

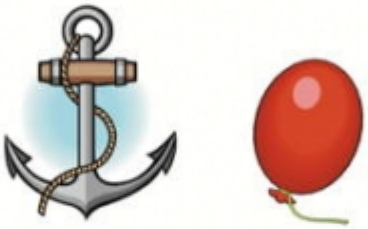

6.

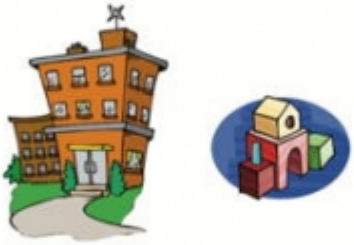