Count the Dinosaurs and Circle the Number

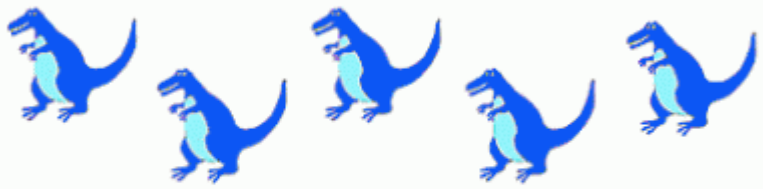

5768

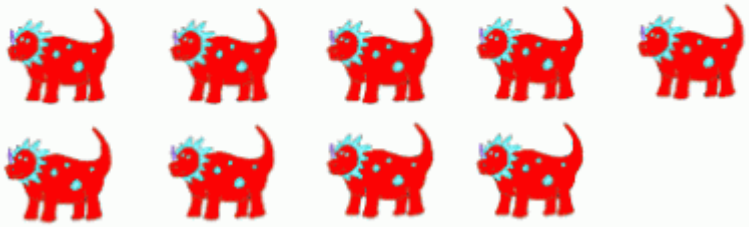

8759

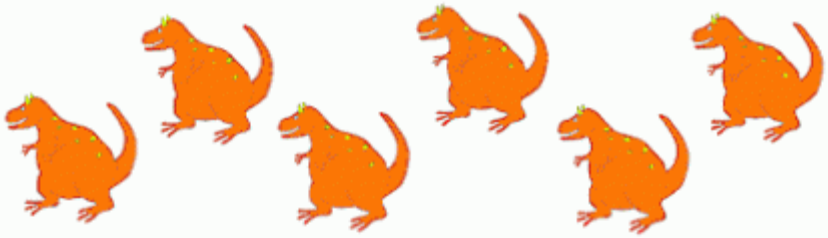

6978

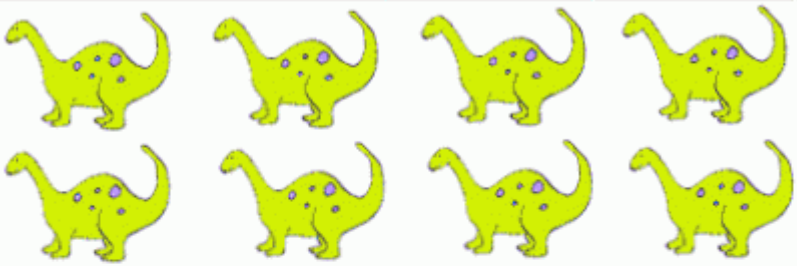

7856

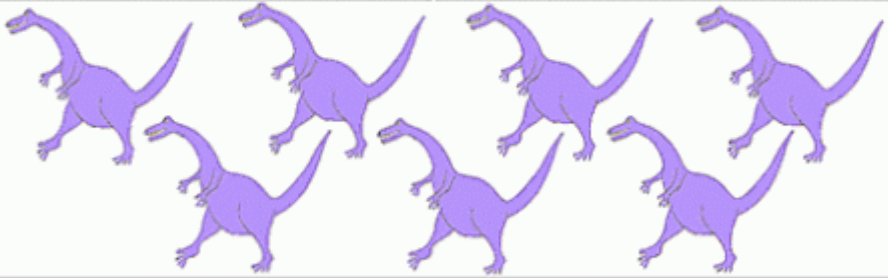

5967

www.ziggityzoom.com