Name Date

WHICH HAS MOST? SHEET 1

Circle the group with the most.

Example	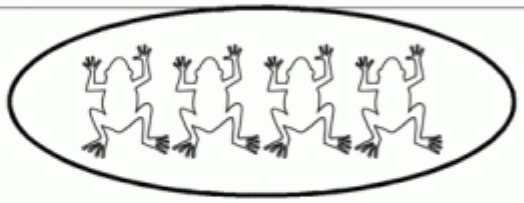	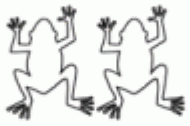
1)	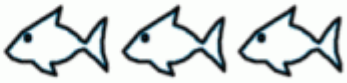	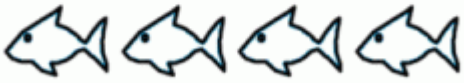
2)	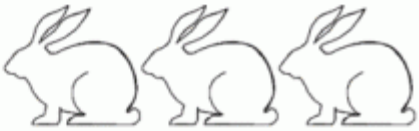	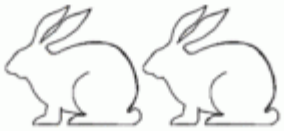
3)	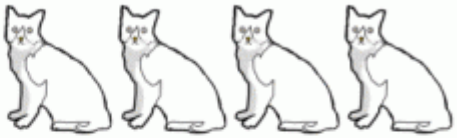	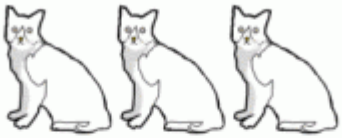
4)	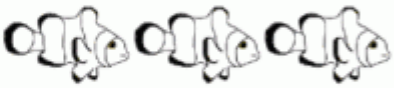	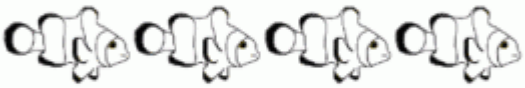
5)	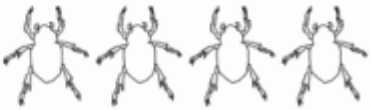	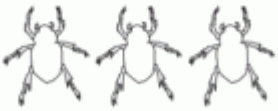

Free Math sheets, Math games and Math help
MATH-SALAMANDERS.COM