Look carefully at some 3-D shapes and fill in the spaces in the table below:

Shape Name	**Shape Picture**	**Number of triangular faces**	**Number of rectangular faces (including squares)**	**Number of hexagonal faces**	**Number of octagonal faces**
Cube	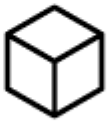	0	6	0	0
Cuboid	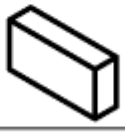				
Triangular prism	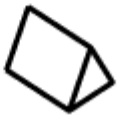				
Hexagonal prism	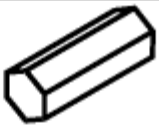				
Octagonal prism	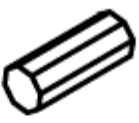				
Square based pyramid	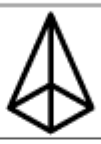				
Tetrahedron	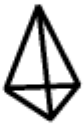				
Octahedron	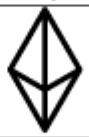				

Name: