Name Date

DOMINO ADDITION SHEET 1

Count the number of dots on each domino and fill in the total.

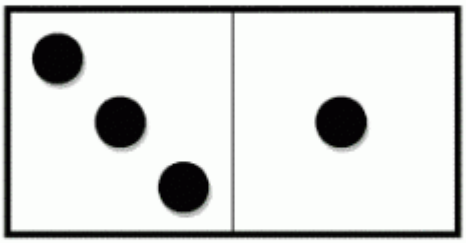

How many spots? _____

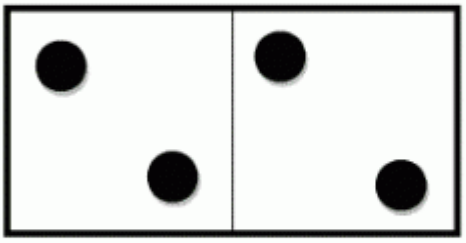

How many spots? _____

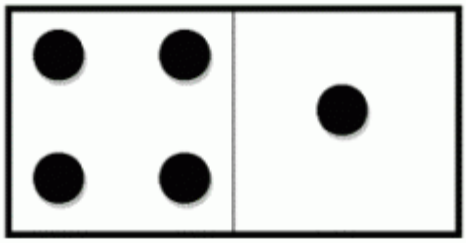

How many spots? _____

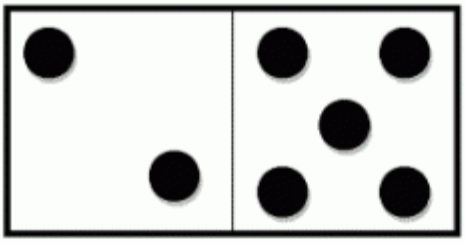

How many spots? _____

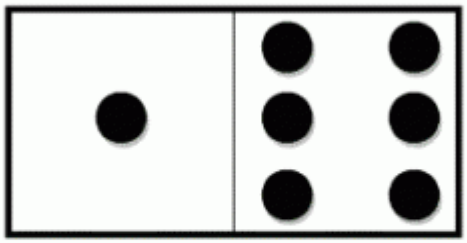

How many spots? _____

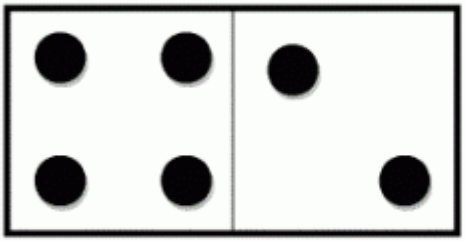

How many spots? _____

©2010 Math Salamanders Ltd.
MATH-SALAMANDERS.COM