Name Date

WHO HAS MOST? TO £5 SHEET 1

Work out how much money is in each box, then use the correct symbol: >, < or = to show whether Newton or Quadra has the most money.

Newton	Symbol	Quadra
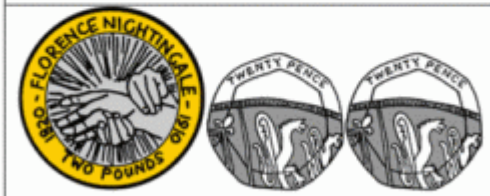 £2.40	<	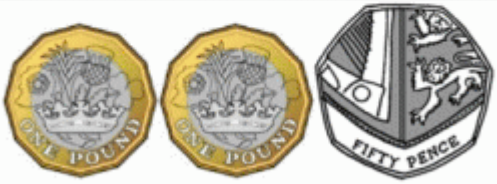 £2.50
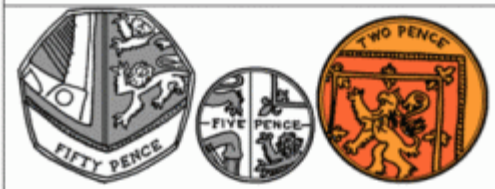		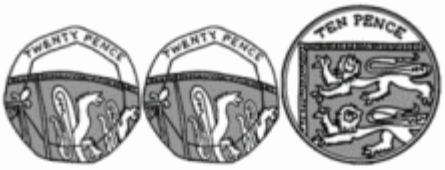
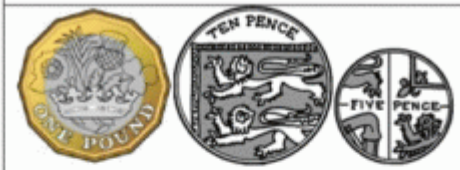		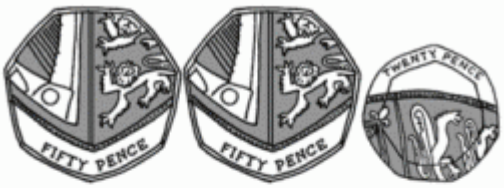
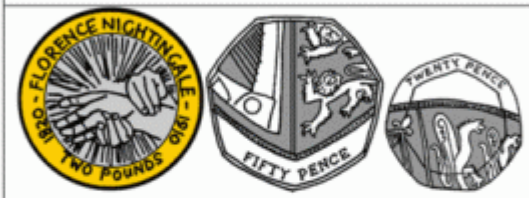		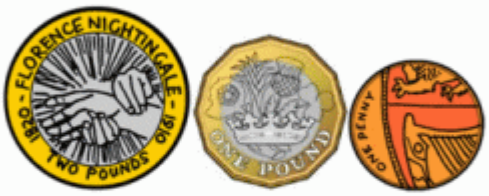
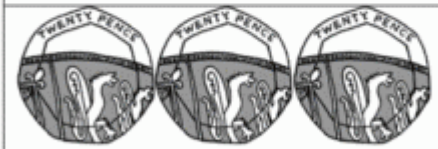		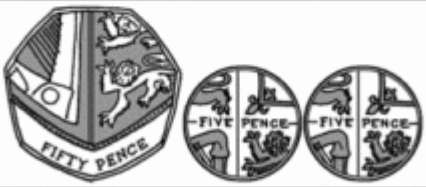