Name Date

GREATER, LESS AND EQUAL SHEET 3

Circle the correct choice.

1)	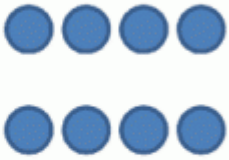	is greater than > is equal to = is less than <	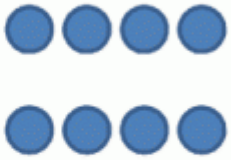
2)	6	is greater than > is equal to = is less than <	5
3)	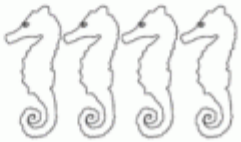	is greater than > is equal to = is less than <	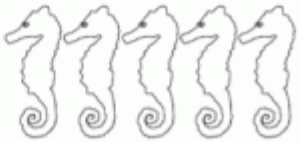
4)	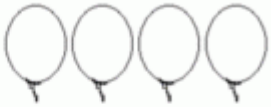	is greater than > is equal to = is less than <	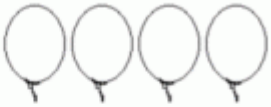
5)	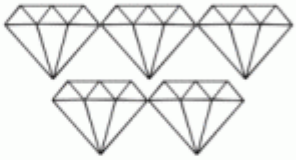	is greater than > is equal to = is less than <	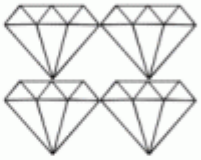
6)	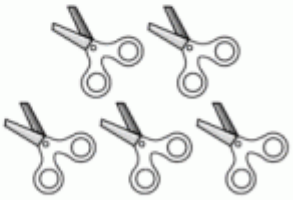	is greater than > is equal to = is less than <	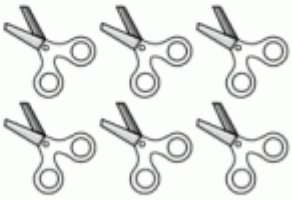

Free Math sheets, Math games and Math help
MATH-SALAMANDERS.COM