Name Date

# COUNT THE COINS TO $1 SHEET 1

Write the total amount of money at the end of each row.

| | |
|---|---|
| 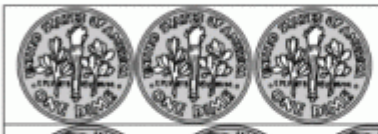 | 30¢ |
| 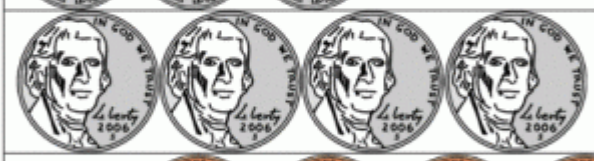 | _____ |
| 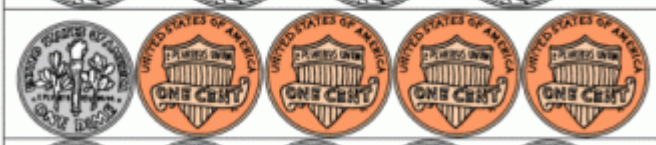 | _____ |
| 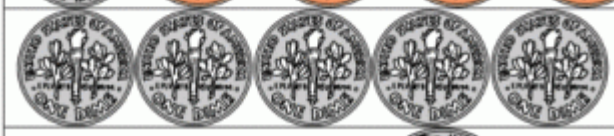 | _____ |
| 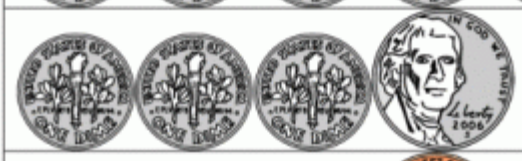 | _____ |
| 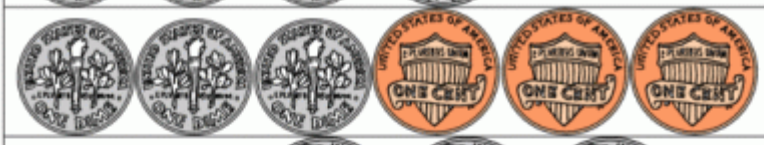 | _____ |
| 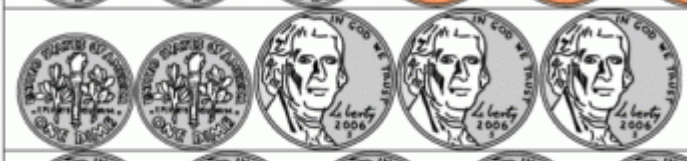 | _____ |
| 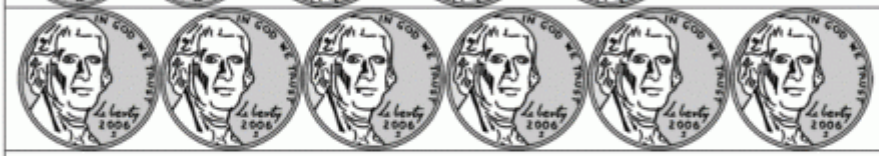 | _____ |
| 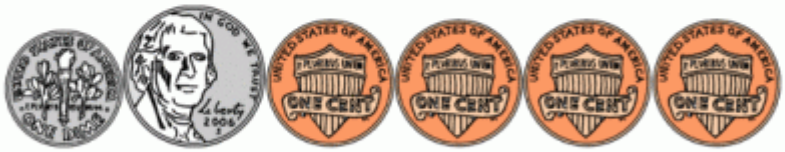 | _____ |